Math Practice Questions

- Developmental Math Supplemental Test
- ACCUPLACER Advanced Algebra and Functions
- Calculus Readiness Test

Placement Testing Hours
Monday: 9:00 a.m. or 1:00 p.m.
Tuesday: 3:00 p.m.
Wednesday: 3:00 p.m.
Thursday: 9:00 a.m. or 1:00 p.m.

Testing Center
Educational Services Building Room 108
7411 85th Avenue North
Brooklyn Park, MN 55445
Intersection of 85th Avenue and West Broadway
Phone: 763-424-0928
Email Address: testingcenter@nhcc.edu

CONTENT

About the Placement Test		Page 2
General Test and Review Information		Page 3
About Math Placement Test		Page 4
Math Review		Page 5
Developmental Math		Page 5 – 9
NHCC's Sample Questions	Page 5 – 9	
NHCC Answer Key	Page 9	
Next Generation Advance Algebra and Functions		Page 10 – 21
Content Area	Page 10	
Accuplacer's Sample Questions	Page 11 - 16	
Accuplacer Answer Key	Page 17	
Accuplacer Problem Review	Page 17 – 21	
Calculus Readiness		Page 22 – 28
NHCC's Sample Questions	Page 22 – 28	
NHCC Answer Key	Page 28	

About the Placement Test

Dear Student,

Thank you for choosing to pursue your academic, professional, and personal goals here at North Hennepin Community College (NHCC). This packet contains sample questions intended to help the student review for the Arithmetic, Algebra, and College Level Math subjects of the Accuplacer.

The sample questions in this packet are intended to be one of several resources available to aid the student's review of mathematical content. Students are encouraged to take advantage of other resources to aid review, including the websites that are listed within this packet.

We wish you success in all your endeavors here at North Hennepin Community College!

Best wishes,

Testing Center Staff

Placement

Course placement in Math courses will be at either developmental or college-level. Courses numbered 1000 or below are developmental courses designed to prepare students for success in college-level courses. Developmental credits do not apply toward a certificate, diploma, or degree. Courses numbered 1000 or above are considered college-level that meet college-level standards. College credits apply toward the requirements of a certificate, diploma, or degree.

Guidelines

Students must register for courses according to their placement or for a lower course, but not for a higher course. Students may retest only once a semester for a $10 fee. Otherwise, student must complete each course with a "C" or better before moving to the next level.

Placement test results will be available immediately upon completing the test. The Testing Advisor will explain the test results, course placement, and the next steps in the enrollment process. Students must complete **Online Orientation in D2L** before they can register for a one-on-one **Registration Session**. Course registration will be available after meeting with an advisor in a Registration Session. PSEO and International students will not be able to access this until fully accepted.

Placement Test Waiver

You may be eligible for a placement test waiver, which could exempt you from taking one or more subjects on the placement test. Students can submit documents to be eligible for three possible testing waivers: Reading, English, and/or Math. Complete the Placement Test Waiver Request form to submit documentation (score reports or transcripts), but make sure to carefully review the requirements and the criteria needed to be eligible for a waiver.

General Test & Review Information

How to take the placement test

- Apply to the college – www.nhcc.edu/admissions or in person at the Student Info Desk
- **Schedule an appointment** to take the placement test. Complete the Remote Placement Testing Request form to determine if you can take the Accuplacer test remotely through Zoom – testing from home. Monday 9:00 or 1:00, Tuesday 3:00, Wednesday 3:00. Thursday 9:00 or 1:00.
- Review! Use this study packet and other recommended resources listed below.
- Students may retest only once a semester for a $10 fee.
- Show up! Bring **photo identification** (passport, state ID, driver's license) to your appointment, we cannot allow students to test without identification. Arrive at least early to set up your computer for your appointment. The test is not timed, however you should assume that it will take approximately 60 minutes to complete.
- Bring ACT or SAT scores to determine waiver eligibility. An ACT Math subscore of 22 or higher, or a SAT Math subscore of 530 or higher will place you into College Algebra.

In addition to this study packet, try these other review resources:

- **Accuplacer Study App –** Create an account and log in to take "Next Generation Practice Tests." Select "Advanced Algebra and Functions" and "Learn as You Go" to show the correct answer and receive rationale for the answer to each question. https://accuplacerpractice.collegeboard.org/login.
- **Math Help –** Review individual content areas covered in Accuplacer math tests, with online practice tests and instruction. https://member.mathhelp.com/courses/test_prep/151.
- **ARCC Math Videos** – Tutorials for different topics on the Math placement test. http://www.anokaramsey.edu/resources/tutoring-services/tutoring-services/msc-video-modules/.
- **Test Prep Review –** Online practice tests for Math. Provides additional self-assessment modules. https://www.mometrix.com/academy/accuplacer-test/next-generation-accuplacer/next-generation-accuplacer-advanced-algebra-and-function/
- **Complete Test Preparation –** Reviews subject area material and practice questions.
  - https://www.test-preparation.ca/pdf/ACCUPLACER-Math-practice.pdf
  - https://www.test-preparation.ca/accuplacer/accuplacer-math/
- **Union Test Prep** – Practice Accuplacer tests for Advanced Algebra and Functions. https://uniontestprep.com/accuplacer-test/practice-test/next-generation-advanced-algebra-and-functions/pages/1.
- **PCCC** – Online practice tests for Arithmetic, and Algebra. Includes video explanations how to solve each question. http://accuprep.pccc.edu/.
- **Khan Academy** – Access free SAT practice questions and step-by-step video tutorials of math topics ranging from early math to advanced math. Visit their website at http://www.khanacademy.org.
- **IXL** – Review topics in Algebra 1, Algebra 2, Geometry, and Precalculus. Visit https://www.ixl.com/math/.
- **Ed Ready** – Online practice tests to review topics on Accuplacer. https://edready.org/.

Math Placement Test

Structure

The math placement test is designed to measure student's understanding of content areas in Arithmetic, Algebra, Geometry, Functions and Trigonometry. The test begins with the ACCUPLACER Next Generation Advanced Algebra and Functions test, which has 20 questions, and will either place students into a College Math class based on that score, or require additional tests for placement. An Advanced Algebra and Functions score of less than 235, will start the Developmental Math test with 18 questions. An Advanced Algebra and Functions score of more than 261, will start the Calculus Readiness test with 10 questions. Test scores and placement are available immediately after completing the test. The Testing Advisor will explain test results and course placements to each student.

Guidelines

The placement test is not timed. Students are **not permitted** to use a personal calculator, a calculator tool on the computer or the Internet. The ACCUPLACER calculator is the only calculator students may use, and it only appears on certain questions.

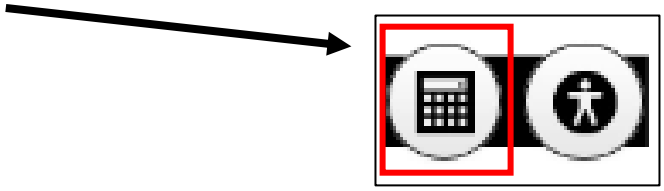

A calculator button will be displayed right next to the Accessibility button on the toolbar.

The sample questions in this packet are not intended to be exhaustive, but to aid the student's review of certain math concepts. The first set of problems was developed by faculty at NHCC, including a review section, which explains how to solve the problems. The second set of questions is from College Board, the creators of the ACCUPLACER. To aid study, external study resources and practice questions are listed on the previous page.

Students are highly encouraged to review for the math placement test before taking it. Take advantage of the resources and references provided by the Testing Center, as well as others you are aware of that may help your performance on the test.

Developmental Math Practice Questions

Calculators not allowed

1. Simplify: -7 – (-4)

a. 3

b. -3

c. -11

d. 11

e. 28

2. Simplify: -7 + (-4)

a. 3

b. -3

c. -11

d. 11

e. 28

3. Simplify: 10 – (-5)

a. 15

b. 5

c. -5

d. -2

e. -15

4. Simplify: -10 + 5

a. 15

b. 5

c. -5

d. -2

e. -15

5. Simplify: -30 ÷ (-5)

a. -35

b. -6

c. -5

d. 5

e. 6

6. Simplify: -35 ÷ 7

a. -28

b. -6

c. -5

d. 5

e. 6

7. Simplify: $\frac{8}{3}-\frac{2}{3}$

a. 6

b. $\frac{10}{3}$

c. 2

d. 1

e. $\frac{5}{3}$

8. Simplify: $1\frac{2}{3}+\frac{1}{3}$

a. 6

b. $\frac{10}{3}$

c. 2

d. 1

e. $\frac{5}{3}$

9. Simplify: $\frac{3}{4}+\frac{1}{3}$

a. $\frac{4}{7}$

b. $\frac{2}{7}$

c. $\frac{2}{3}$

d. $\frac{13}{12}$

e. $\frac{5}{12}$

10. Simplify: $\frac{2}{15}+\frac{2}{3}$

a. $\frac{4}{5}$

b. $\frac{2}{9}$

c. $\frac{4}{18}$

d. $\frac{4}{15}$

e. $\frac{5}{12}$

11. Simplify: $\frac{4}{7}\times\frac{7}{16}$

a. $\frac{11}{23}$

b. $\frac{11}{4}$

c. $\frac{64}{49}$

d. $\frac{5}{4}$

e. $\frac{1}{4}$

12. Simplify: $\frac{5}{9}\times\frac{6}{25}$

a. $\frac{11}{23}$

b. $\frac{11}{4}$

c. $\frac{2}{15}$

d. $\frac{5}{4}$

e. $\frac{1}{4}$

13. Simplify: 1000×0.0372

a. 3.72

b. 0.000372

c. 0.00372

d. 372

e. 37.2

14. Simplify: $0.0372 \div 100$

a. 3.72

b. 0.000372

c. 0.00372

d. 372

e. 37.2

15. Simplify: 3 – 1.75

a. 4.75

b. 1.75

c. 1.25

d. 1.72

e. 0.75

16. Simplify: 5.8 + 3.55

a. 9.35

b. 4.13

c. 1.25

d. 8.35

e. 11.15

17. Simplify: $2 + 2 \times 4 - 3$

a. 13

b. 4

c. 9

d. 7

e. 15

18. Simplify: $24 \div 2 \times 6 - 4$

a. -2

b. 24

c. 6

d. -18

e. 68

19. Simplify: 7 – (2 + 9)

a. 14

b. -4

c. 18

d. 4

e. -14

20. Simplify: 7 – 8(3 – 5) + 15

a. 38

b. 17

c. 6

d. 4

e. -14

21. Evaluate the expression $\frac{1}{3}ab$ when $a = 5$ and $b = 6$ and simplify

a. 10

b. 20

c. 1

d. $\frac{11}{3}$

e. 80

22. Evaluate the expression $\frac{1}{2}h(B+b)$ when $h = 7$, $B = 3$, $b = 5$ and simplify

a. 14

b. 20

c. 28

d. $11\frac{1}{2}$

e. 80

23. Evaluate the expression $(a + b)^2$ when $a = 5$ and $b = 3$ and simplify

a. 34

b. 64

c. 225

d. 16

e. 45

24. Evaluate $\frac{-b+\sqrt{b^2-4ac}}{2a}$ when $a = 3$, $b = -5$, $c = -2$ and simplify

a. 1

b. 2

c. 3

d. 6

e. 9

25. Simplify: $(2 - 5)^2 + 9 \div 3$

a. -6

b. 0

c. 6

d. 12

e. 2

26. Simplify: $15 - (9 - 6)^2 + 45 \div 15$

a. -99

b. 0

c. 9

d. 12

e. 2

27. Simplify: $4(x - 2) - 3(x - 1)$

a. $7x - 11$

b. $7x - 8$

c. $x - 11$

d. $x - 5$

e. $x - 3$

28. Simplify: $-3(y + 5) + 4(y - 5)$

a. $7y - 5$

b. $7y - 35$

c. $y - 5$

d. $35y$

e. $y - 35$

29. Simplify: $3a + 2b - 5a - 4a + 2b + 3$

a. $-12a + 4b + 3$

b. $-6a + 4b + 3$

c. $3a + 6b + 3$

d. $-a + 7b$

e. ab

30. Simplify: $-5x + 9y - 5x - 8 + 3x + 7$

a. $-7x + 9y - 1$

b. $3x + 9y + 15$

c. $-7x - 1$

d. $-7x + 9y - 15$

e. $12xy - 1$

31. Solve: $2(a + 5) = -4(a - 4)$

a. $a = 4$

b. $a = 1$

c. $a = 2$

d. $a = \frac{1}{3}$

e. $a = -1$

32. Solve: $4 - 3(x + 8) = 2(x + 5)$

a. $x = 6$

b. $x = 2$

c. $x = -6$

d. $x = -2$

e. $x = \frac{18}{5}$

33. Solve: $2x - 1 = 5x + 8$

a. $x = 3$

b. $x = -2$

c. $x = 1$

d. $x = \frac{1}{3}$

e. $x = -3$

34. Solve: $-2(w - 1) = 8 - 3(w + 2)$

a. $w = 4$

b. $w = -4$

c. $w = \frac{12}{5}$

d. $w = 0$

e. $w = -2$

35. Solve: $2 + x + 7x = 7 - 2x + 10$

a. $x = 15$

b. $x = \frac{2}{3}$

c. $x = 3$

d. $x = \frac{3}{2}$

e. $x = -1$

36. Solve: $y + 7 - 3y = 7 - 5y + 10$

a. $x = 15$

b. $y = \frac{10}{3}$

c. $x = 3$

d. $x = \frac{3}{2}$

e. $x = -1$

Developmental Math Answer Key

1	2	3	4	5	6	7	8	9	10	11	12
B	C	A	C	E	C	C	C	D	A	E	C

13	14	15	16	17	18	19	20	21	22	23	24
E	B	C	A	D	E	B	A	A	C	B	B

25	26	27	28	29	30	31	32	33	34	35	36
D	C	D	E	B	A	B	C	E	D	D	B

ACCUPLACER Advanced Algebra and Functions Sample Questions

The Next-Generation Advanced Algebra and Functions placement test is a computer adaptive assessment of test-takers' ability for selected mathematics content. Questions will focus on a range of topics, including a variety of equations and functions, including linear, quadratic, rational, radical, polynomial, and exponential. Questions will also delve into some geometry and trigonometry concepts. In addition, questions may assess a student's math ability via computational or fluency skills, conceptual understanding, or the capacity to apply mathematics presented in a context. All questions are multiple choice in format and appear discretely (stand alone) across the assessment. The following knowledge and skill categories are assessed:

- Linear equations
- Linear applications
- Factoring
- Quadratics
- Functions
- Radical and rational equations
- Polynomial equations
- Exponential and logarithmic equations
- Geometry concepts
- Trigonometry

 © 2017 The College Board.

Advanced Algebra and Functions Sample Questions

Choose the best answer. If necessary, use the paper you were given.

1. Function g is defined by $g(x) = 3(x + 8)$. What is the value of $g(12)$?

   A. –4

   B. 20

   C. 44

   D. 60

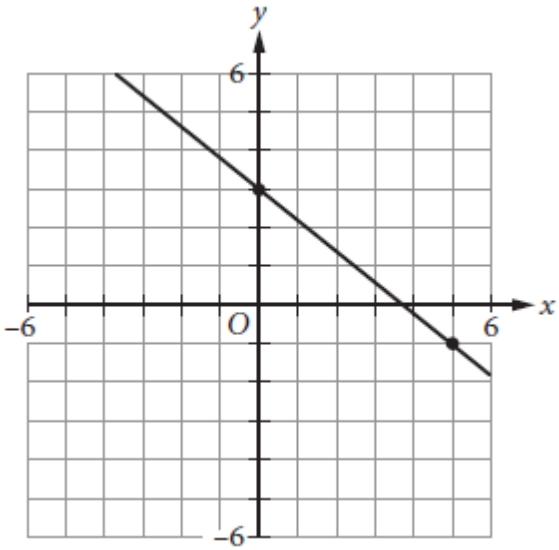

2. Which of the following is an equation of the line that passes through the point (0, 0) and is perpendicular to the line shown above?

   A. $y = \frac{5}{4}x$

   B. $y = \frac{5}{4}x + 3$

   C. $y = -\frac{4}{5}x$

   D. $y = -\frac{4}{5}x + 3$

3.

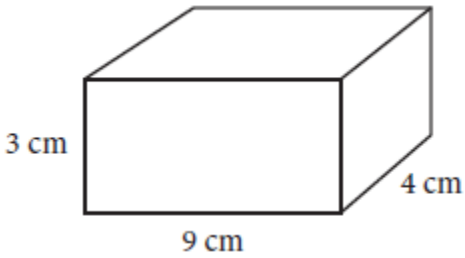

The surface area of a right rectangular prism can be found by finding the sum of the area of each of the faces of the prism. What is the surface area of a right rectangular prism with length 4 centimeters (cm), width 9 cm, and height 3 cm? (Area of a rectangle is equal to length times width.)

   A. 75 cm^2

   B. 108 cm^2

   C. 120 cm^2

   D. 150 cm^2

4. Which of the following expressions is equivalent to $(x + 7)(x^2 - 3x + 2)$?

   A. $x^3 - 3x^2 + 2x + 14$

   B. $x^3 + 4x^2 - 19x + 14$

   C. $x^3 - 3x + 14$

   D. $x^2 - 2x + 9$

© 2017 The College Board.

5.

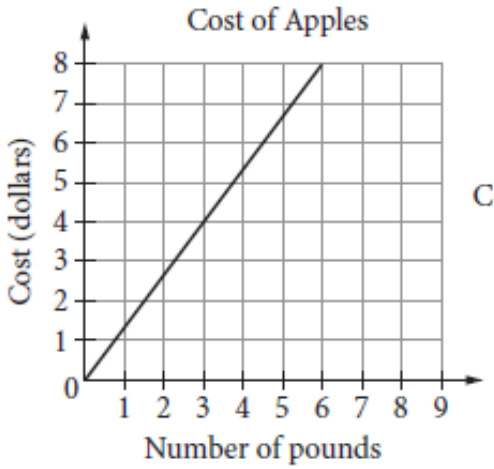

The graph below shows the cost, in dollars, of apples as a function of the number of pounds of apples purchased at a particular grocery store. The equation above defines the cost C, in dollars, for p pounds of pears at the same store. Which of the following statements accurately compares the cost per pound of apples and the cost per pound of pears at this store?

Cost of Pears: $C = \frac{7}{5}p$

A. Apples cost approximately \$0.07 less per pound than pears do.
B. Apples cost approximately \$0.04 less per pound than pears do.
C. Apples cost approximately \$0.73 less per pound than pears do.
D. Apples cost approximately \$0.62 more per pound than pears do.

6. Which of the following is the graph of a function where $y = f(x)$?

A.

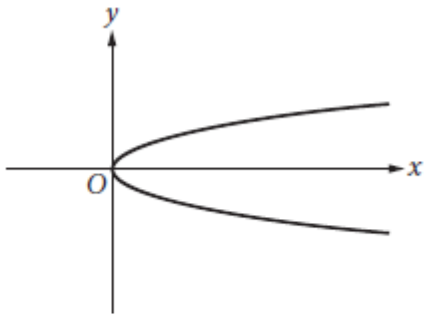

C.

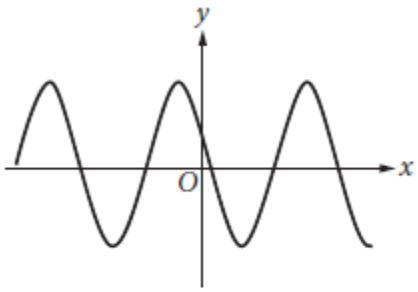

B.

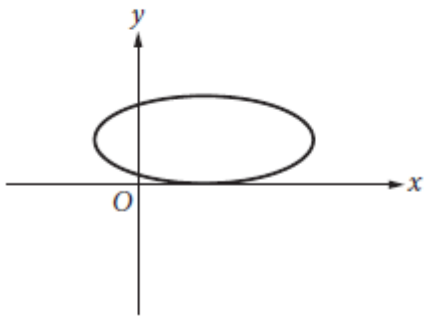

D.

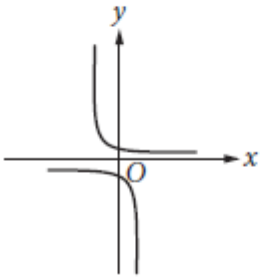

 © 2017 The College Board.

7. Which of the following expressions is equivalent to $3x^2 + 6x - 24$?

A. $3(x + 2)(x - 4)$

B. $3(x - 2)(x + 4)$

C. $(x + 6)(x - 12)$

D. $(x - 6)(x + 12)$

8. A biologist puts an initial population of 500 bacteria into a growth plate. The population is expected to double every 4 hours. Which of the following equations gives the expected number of bacteria, n, after x days? (24 hours = 1 day)

A. $n = 500(2)^x$

B. $n = 500(2)^{6x}$

C. $n = 500(6)^x$

D. $n = 500(6)^{2x}$

9. $x^2 + 5x - 9 = 5$

Which of the following values of x satisfies the equation above?

A. 7

B. 3

C. -2

D. -7

10.

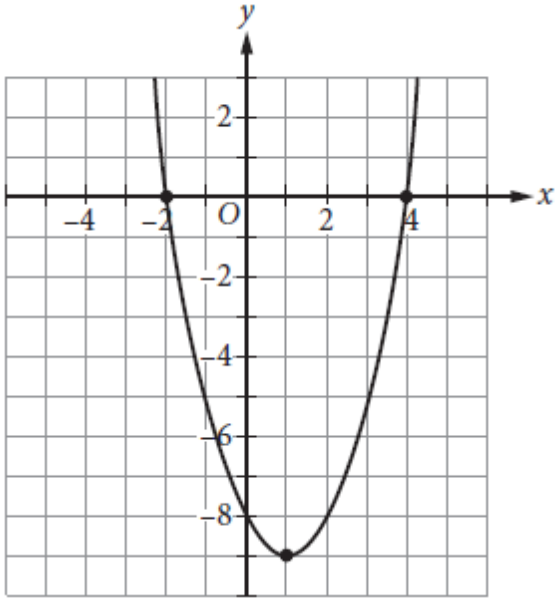

The graph of $y = f(x)$ is shown in the xy-plane.

Which of the following equations could define $f(x)$?

A. $f(x) = x^2 - 2x - 8$

B. $f(x) = -x^2 + 2x - 8$

C. $f(x) = (x - 2)(x + 4)$

D. $f(x) = -(x - 1)^2 - 9$

© 2017 The College Board.

11. Which of the following best describes the range of $y = -2x^4 + 7$

A. $y \leq -2$

B. $y \geq 7$

C. $y \leq 7$

D. All real numbers

12. For which of the following equations is $x = 6$ the only solution?

A. $(6x)^2 = 0$

B. $(x - 6)^2 = 0$

C. $(x + 6)^2 = 0$

D. $(x - 6)(x + 6) = 0$

13. If $f(x) = x^2 + 3x + 1$, what is $f(x + 2)$?

A. $x^2 + 3x + 3$

B. $(x + 2)^2 + 3(x + 2) + 1$

C. $(x + 2)(x^2 + 3x + 1)$

D. $x^2 + 3x + 9$

14. What, if any, is a real solution to $\sqrt{5x + 1} + 9 = 3$?

A. $-\frac{1}{5}$

B. 7

C. $\frac{143}{5}$

D. There is no real solution

15. If $x \neq -2$ and $x \neq -\frac{3}{2}$, what is the solution to $\frac{5}{x+2} = \frac{x}{2x-3}$?

A. 3 and 5

B. 2 and $-\frac{3}{2}$

C. -2 and $\frac{3}{2}$

D. -3 and -5

 © 2017 The College Board.

16. Triangle JKL and triangle PQR are shown above. If $\angle J$ is congruent to $\angle P$, which of the following must be true in order to prove that triangles JKL and PQR are congruent?

A. $\angle L \cong \angle R$ and $JL = PR$

B. $KL = QR$ and $PR = JL$

C. $JK = PQ$ and $KL = QR$

D. $\angle K \cong \angle Q$ and $\angle L \cong \angle R$

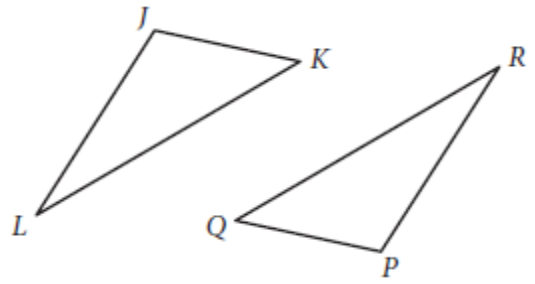

17. In the function $f(x) = a(x + 2)(x - 3)^b$, a and b are both integer constants and b is positive. If the end behavior of the graph of $y = f(x)$ is <u>positive</u> for both very large negative values of x, and very large positive values of x, what is true about a and b?

A. a is negative, and b is even.

B. a is positive, and b is even.

C. a is negative, and b is odd.

D. a is positive, and b is odd.

18. Which of the following equations is equivalent to $2^{5x} = 7$?

A. $x = \log_2(\frac{7}{5})$

B. $x = \frac{\log_2 7}{5}$

C. $x = \frac{\log_7 2}{5}$

D. $x = \frac{\log_7 5}{2}$

 © 2017 The College Board.

19. If $x > 0$ and $y > 0$, which of the following expressions is equivalent to $\frac{x-y}{\sqrt{x}-\sqrt{y}}$?

A. $\frac{x-y}{\sqrt{x-y}}$

B. $\sqrt{x-y}$

C. $\sqrt{x}+\sqrt{y}$

D. $x\sqrt{x}+y\sqrt{y}$

20. In triangle ABC, angle C is a right angle. If $\cos A = \frac{5}{8}$ what is the value of $\cos B$?

A. $\frac{3}{8}$

B. $\frac{5}{8}$

C. $\frac{\sqrt{39}}{8}$

D. $\frac{\sqrt{89}}{8}$

 © 2017 The College Board.

Accuplacer Advanced Algebra and Functions Answer Key

1	2	3	4	5	6	7	8	9	10
D	A	D	B	A	C	B	B	D	A

11	12	13	14	15	16	17	18	19	20
C	B	B	D	A	A	D	B	C	C

Rationales

1. **Choice D is correct.** The value of $g(12)$ can be found by substituting 12 for x in the equation for $g(x)$. This yields $g(12) = 3(12 + 8)$, which is equivalent to 3(20) or 60. Choice A is incorrect. This answer represents the value of x in the equation $12 = 3(x + 8)$. Choice B is incorrect. This answer represents the value of the expression in parentheses. Choice C is incorrect. This answer is a result of incorrectly distributing the 3 through the expression in parentheses: $g(12) = 3(12) + 8$.

2. **Choice A is correct.** The slopes of perpendicular lines are negative reciprocals of each other. The slope of the line in the graph is $-\frac{4}{5}$. The negative reciprocal of $-\frac{4}{5}$ is $\frac{5}{4}$. A line that passes through the point (0, 0) has a y-intercept of 0. Therefore, the equation $y = \frac{5}{4}x + 0$, or $y = \frac{5}{4}x$, is correct. Choice B is incorrect because it is an equation of a line that is perpendicular to the line shown, but it does not pass through the origin. Choice C is incorrect because this equation is parallel to the line shown, not perpendicular. Choice D is incorrect because it is the equation of the line shown in the graph.

3. **Choice D is correct.** The surface area of the rectangular prism is the total area of each of the faces of the prism and can be written as 2(length × width) + 2(height × width) + 2(length × height), which is 2(4 cm × 9 cm) + 2(3 cm × 9 cm) + 2(4 cm × 3 cm), or 150 cm^2. Choice A is incorrect because it is half the surface area of the prism. Choice B is incorrect because it is the volume of the prism. Choice C is incorrect because it is 30 units less than the surface area of the prism described.

4. **Choice B is correct.** Using the distribution property, the given expression can be rewritten as $x(x^2) + x(-3x) + x(2) + 7(x^2) + 7(-3x) + 7(2)$. Further simplifying results in $x^3 - 3x^2 + 2x + 7x^2 - 21x + 14$. Finally, adding like terms yields $x^3 + 4x^2 - 19x + 14$. Choices A, C, and D are incorrect because they each result from errors made when performing the necessary distribution and adding like terms.

 © 2017 The College Board.

5. **Choice A is correct.** The cost per pound of apples can be determined by the slope of the graph as about \$1.33 per pound. The cost per pound of pears can be determined by the slope of the line defined by the equation $C = \frac{7}{5}p$. The slope of the line defined by C is $\frac{7}{5}$, so the cost per pound of pears is \$1.40. Therefore, the apples cost approximately \$0.07 less per pound than pears do. Choice B is incorrect. This is the result of misreading the cost per pound of apples as \$0.67 and the cost per pound of pears as \$0.71 and then finding the difference between the two values. Choice C is incorrect. This is the result of misreading the cost per pound of apples from the graph as \$0.67 and then subtracting the cost per pound of pears, \$1.40. Choice D is incorrect. This is the result of misreading the cost per pound of pears as \$0.71 and then subtracting this value from the cost per pound of apples, \$1.33.

6. **Choice C is correct.** A function has one output for each input. Each x-value on this graph corresponds to only one y-value. Choices A, B, and D are incorrect because each has x-values that correspond to more than one y-value.

7. **Choice B is correct.** The expression $3(x - 2)(x + 4)$ can be expanded by first multiplying $(x - 2)$ by 3 to get $(3x - 6)$ and then multiplying $(3x - 6)$ by $(x + 4)$ to get $3x^2 + 6x - 24$. Choice A is incorrect because it is equivalent to $3x^2 - 6x - 24$. Choice C is incorrect because it is equivalent to $x^2 - 6x - 72$. Choice D is incorrect because it is equivalent to $x^2 + 6x - 72$.

8. **Choice B is correct.** An exponential function can be written in the form $y = ab^t$ where a is the initial amount, b is the growth factor, and t is the time. In the scenario described, the variable y can be substituted with n, the total number of bacteria, and the initial amount is given as 500, which yields $n = 500b^t$. The growth factor is 2 because the population is described as being expected to double, which gives the equation $n = 500(2)^t$. The population is expected to double every 4 hours, so for the time to be x days, x must be multiplied by 6 (the number of 4-hour periods in 1 day). This gives the final equation $n = 500(2)^{6x}$. Choices A, C, and D are incorrect. Choice A does not account for the six 4-hour periods per day, choice C uses the number of time periods per day as the growth rate, and choice D uses the number of time periods per day as the growth rate and multiplies the exponent by the actual growth rate.

9. **Choice D is correct.** Subtracting 5 from both sides of the equation gives $x^2 + 5x - 14 = 0$. The left-hand side of the equation can be factored, giving $(x + 7)(x - 2) = 0$. Therefore, the solutions to the quadratic equation are $x = -7$ and $x = 2$. Choice A is incorrect because $7^2 + 5(7) - 9$ is not equal to 5. Choice B is incorrect because $3^2 + 5(3) - 9$ is not equal to 5. Choice C is incorrect because $(-2)^2 + 5(-2) - 9$ is not equal to 5.

 © 2017 The College Board.

10. Choice A is correct. The graph of $y = f(x)$ crosses the x-axis at $x = -2$ and $x = 4$, crosses the y-axis at $y = 8$, and has its vertex at the point $(1, -9)$. Therefore, the ordered pairs $(-2, 0)$, $(4\ 0)$, , $(0, -8)$, and $(1, -9)$ must satisfy the equation for $f(x)$. Furthermore, because the graph opens upward, the equation defining $f(x)$ must have a positive leading coefficient. All of these conditions are met by the equation $f(x) = x^2 - 2x - 8$. Choice B is incorrect. The points $(-2, 0)$, $(4, 0)$, $(0, -8)$, and $(1, -9)$, which are easily identified on the graph of $y = f(x)$, do not all satisfy the equation $f(x) = -x^2 + 2x - 8$; only $(0, -8)$ does. Therefore $f(x) = -x^2 + 2x - 8$ cannot define the function graphed. Furthermore, because the graph opens upward, the equation defining $y = f(x)$ must have a positive leading coefficient, which $f(x) = -x^2 + 2x - 8$ does not. Choice C is incorrect. The points $(-2, 0)$, $(4, 0)$, $(0, -8)$, and $(1, -9)$, which are easily identified on the graph of $y = f(x)$, do not all satisfy the equation $f(x) = (x - 2)(x + 4)$; only $(0, -8)$ does. Therefore, $f(x) = (x - 2)(x + 4)$ cannot define the function graphed. Choice D is incorrect. Though the vertex $(1, -9)$ does satisfy the equation $f(x) = -(x - 1)^2 - 9$, the points $(-2, 0)$, $(4, 0)$, and $(0, -8)$ do not. Therefore, $f(x) = -(x - 1)^2 - 9$ cannot define the function graphed. Furthermore, because the graph opens upward, the equation defining $y = f(x)$ must have a positive leading coefficient, which $f(x) = -(x - 1)^2 - 9$ does not.

11. Choice C is correct. The range of a function describes the set of all outputs, y, that satisfy the equation defining the function. In the xy-plane, the graph of $y = -2x^4 + 7$ is a U-shaped graph that opens downward with its vertex at $(0, 7)$. Because the graph opens downward, the vertex indicates that the maximum value of y is 7. Therefore, the range of the function defined by $y = -2x^4 + 7$ is the set of y-values less than or equal to 7. Choices A, B, and D are incorrect in that choice A doesn't cover the entire range, while choices B and D include values that aren't part of the range.

12. Choice B is correct. The only value of x that satisfies the equation $(x - 6)^2 = 0$ is 6. Choice A is incorrect because $x = 0$ is the only solution to the equation $(6x)^2 = 0$. Choice C is incorrect because $x = -6$ is the only solution to the equation $(x + 6)^2 = 0$. Choice D is incorrect because although $x = 6$ is a solution to the equation $(x - 6)(x + 6) = 0$, $x = -6$ is another solution to the equation.

13. Choice B is correct. Substituting $x + 2$ for x in the original function gives $f(x + 2) = (x + 2)^2 + 3(x + 2) + 1$. Choice A is incorrect. This is $f(x) + 2$. Choice C is incorrect. This is $(x + 2)f(x)$. Choice D is incorrect. This is $f(x) + 2^3$.

 © 2017 The College Board.

14. **Choice D is correct.** Subtracting 9 from both sides of the equation yields $5x + 1 = -6$, and there are no real values of x that result in the square root of a number being negative, so the equation has no real solution. Choices A and C are incorrect due to computational errors in solving for x and not checking the solution in the original equation. Choice B is incorrect because it is the extraneous solution to the equation.

15. **Choice A is correct.** To solve the equation for x, cross multiply to yield $x(x + 2) = 5(2x - 3)$. Simplifying both sides of the new equation results in $x^2 + 2x = 10x - 15$. Next, subtract $10x$ from both sides of the equation and add 15 to both sides of the equation to yield $x^2 - 8x + 15 = 0$. By factoring the left-hand side, the equation can be rewritten in the form $(x - 3)(x - 5) = 0$. It follows, therefore, that $x = 3$ and $x = 5$. Choices B, C, and D are possible results from mathematical errors when solving the equation for x.

16. **Choice A is correct.** If two angles and the included side of one triangle are congruent to corresponding parts of another triangle, the triangles are congruent. Since angles J and L are congruent to angles P and R, respectively, and the side lengths between each pair of angles, JL and PR, are also equal, then it can be proven that triangles JKL and PQR are congruent. Choices B and C are incorrect because only when two sides and the included angle of one triangle are congruent to corresponding parts of another triangle can the triangles be proven to be congruent, and angles J and P are not included within the corresponding pairs of sides given. Further, side-side-angle congruence works only for right triangles, and it is not given that triangles JKL and PQR are right triangles. Choice D is incorrect because the triangles can only be proven to be similar (not congruent) if all three sets of corresponding angles are congruent.

17. **Choice D is correct.** A polynomial function of even degree with a positive leading coefficient will have positive end behavior for both very large negative values of x and very large positive values of x. For a polynomial function in the form $f(x) = a\,(x + 2)(x - 3)^b$ to be of even degree with a positive leading coefficient, a must be positive and b must be odd. Choice A is incorrect. If a is negative and b is even, the polynomial function will be of odd degree, with a negative leading coefficient. This results in positive end behavior for very large negative values of x and negative end behavior for very large positive values of x. Choice B is incorrect. If a is positive and b is even, the polynomial function will be of odd degree with a positive leading coefficient. This results in negative end behavior for very large negative values of x and positive end behavior for very large positive values of x. Choice C is incorrect. If a is negative and b is odd, the polynomial function will be of even degree with a negative leading coefficient. This results in negative end behavior on both sides of the function.

 © 2017 The College Board.

18. Choice B is correct. By definition, if $(b)^x = y$, where $b > 0$ and $b \neq 1$, then $x = \log_b y$. Therefore, the given equation $2^{5x} = 7$ can be rewritten in the form $\log_2 7 = 5x$. Next, solving for x by dividing both sides of the equation by 5 yields $\frac{\log_2 7}{5} = x$. Choices A, C, and D are incorrect because they are the result of misapplying the identity, which states that if $(b)^x = y$, where $b > 0$ and $b \neq 1$, then $x = \log_b y$

19. Choice C is correct. Since $x > 0$ and $y > 0$, x can be rewritten as $(\sqrt{x})^2$ and y can be rewritten as $(\sqrt{y})^2$. It follows, then, that $\frac{x-y}{\sqrt{x}-\sqrt{y}}$ can be rewritten as $\frac{(\sqrt{x})^2-(\sqrt{y})^2}{\sqrt{x}-\sqrt{y}}$. Because the numerator is a difference of two squares, it can be factored as $\frac{(\sqrt{x}+\sqrt{y})(\sqrt{x}-\sqrt{y})}{\sqrt{x}-\sqrt{y}}$. Finally, dividing the common factors of $(\sqrt{x}-\sqrt{y})$ in the numerator and denominator yields $\sqrt{x}+\sqrt{y}$. Alternatively, if $\frac{x-y}{\sqrt{x}-\sqrt{y}}$ is multiplied by $\frac{\sqrt{x}+\sqrt{y}}{\sqrt{x}+\sqrt{y}}$, which is equal to 1, and therefore does not change the value of the original expression, the result is $\frac{(x-y)(\sqrt{x}+\sqrt{y})}{(\sqrt{x}-\sqrt{y})(\sqrt{x}+\sqrt{y})}$, which is equivalent to $\frac{x\sqrt{x}+x\sqrt{y}-y\sqrt{x}-y\sqrt{y}}{x-\sqrt{xy}+\sqrt{xy}-y}$. This can be rewritten as $\frac{(x-y)(\sqrt{x}+\sqrt{y})}{(x-y)}$, which can be simplified to $\sqrt{x}+\sqrt{y}$. Choice A is incorrect and may be the result of incorrectly combining $\sqrt{x}-\sqrt{y}$. Choice B is incorrect because it is equivalent to $\frac{x-y}{\sqrt{x-y}}$. Choice D is incorrect and may be the result of misusing the conjugate strategy. Instead of multiplying the numerator and denominator by the quantity $(\sqrt{x}+\sqrt{y})$, they may have been multiplied by $(\sqrt{x}-\sqrt{y})$ and then improperly distributed.

20. Choice C is correct. If triangle ABC is defined as a right triangle, where angle C is the right angle, then the cosine of angle A ($\cos A$) is defined as the ratio $\frac{\text{the length of the side adjacent to angle A}}{\text{the length of the hypotenuse}}$. Since this ratio is defined as $\frac{5}{8}$, then the length of the side opposite angle A, which is also the side adjacent to angle B, can be derived from the Pythagorean theorem: $a^2 + 5^2 = 8^2$, where a represents the length of the side opposite angle A. Solving for a yields $a^2 = 64 - 25 = 39$, so $a = \sqrt{39}$. Then, to determine the cosine of angle B, use the same ratio in relation to angle B: $\cos B = \frac{\text{the length of the side adjacent to angle B}}{\text{the length of the hypotenuse}} = \frac{\sqrt{39}}{8}$. Choice A and D are incorrect and likely results from an error in finding the length of side $\overline{CB}$. Choice B is incorrect and is the value of $\cos A$ and $\sin B$.

 © 2017 The College Board.

Calculus Readiness Practice Test

Calculators not allowed

Function Questions

1. If $f(m) = m^3 - 2m^2 + m$, then $f(-2) =$

   a) -2

   b) 14

   c) -16

   d) -18

   e) None of these

2. If $r(t) = 2t^2 - 7t - 4$, then $r(-1) =$

   a) 5

   b) -13

   c) -9

   d) -5

   e) None of these

3. If $f(x) = 2x + 3$ and $g(x) = \frac{x}{x-1}$, then $g(f(2)) =$

   a) 7

   b) $\frac{3}{4}$

   c) $\frac{4}{3}$

   d) $\frac{5}{4}$

   e) $\frac{7}{6}$

 © 2017 The College Board.

4. If $f(x)=\frac{x+1}{x}$ and $g(x)=x^2+1$, then $g(f(1))=$

a) $\frac{3}{2}$

b) $\frac{2}{3}$

c) 5

d) 2

e) None of these

5. Let $f(x)=\sqrt{2x-3}$. The domain (set of inputs) of the function *f* is the set of all numbers *x* such that

a) $x \geq 0$

b) $x > 2$

c) $x \geq \frac{3}{2}$

d) $x \geq \frac{2}{3}$

e) None of these

6. Let $f(x)=\frac{1}{\sqrt{3-x}}$. The domain (set of inputs) of the functions is the set of all numbers *x* such that

a) $x > 3$

b) $x > 0$

c) $x \leq -3$

d) $x < -3$

e) $x < 3$

 © 2017 The College Board.

Logarithms Questions

7. For $x > 0$, $\log(10x(x+1)) =$

a) $10\log(x)\log(x+1)$

b) $1+\log(x)+\log(x+1)$

c) $\log(10x)-\log(x+1)$

d) $10-\log(x)-\log(x+1)$

e) None of these

8. For $t > 0$, $\log\left(\frac{(t+1)^2}{t}\right) =$

a) $\frac{\log(t+1)^2}{\log(t)}$

b) $\frac{2\log(t+1)}{\log(t)}$

c) $\log\left(\frac{1}{3}\right)$

d) $2\log(t+1)+\log(t)$

e) $2\log(t+1)-\log(t)$

9. If $x = \log_3 50$, then x is a number such that

a) $1 < x < 2$

b) $2 < x < 3$

c) $3 < x < 4$

d) $4 < x < 5$

e) $x > 5$

 © 2017 The College Board.

10. If $\log_2 a = 2.1$ and $\log_2 b = 1.5$, then $\log_2 \frac{2a}{b} =$

a) can't be determined from the given information

b) 0.6

c) 2.6

d) 1.6

e) 3.6

11. If $\log_2 (3x-5) = 3$, then $x =$

a) $\frac{8}{3}$

b) $\frac{2}{3}$

c) $\frac{1}{3}$

d) $\frac{14}{3}$

e) $\frac{13}{3}$

12. If $\log_3 (2x-1) = 2$, then $x =$

a) 5

b) $\frac{3}{2}$

c) $\frac{7}{2}$

d) 3

e) $\frac{1}{2}$

 © 2017 The College Board.

Trigonometry Questions

13.

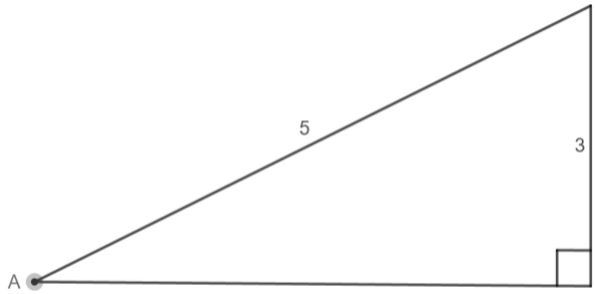

In the figure here (not drawn to scale), what is the value of $\tan A$?

a) $\frac{3}{5}$

b) $\frac{4}{5}$

c) $\frac{5}{3}$

d) $\frac{5}{4}$

e) $\frac{3}{4}$

14. If θ is an acute angle with $\sin\theta = \frac{2}{3}$, what is the value of $\cos\theta$?

a) $\frac{1}{3}$

b) $\frac{5}{3}$

c) $\frac{\sqrt{7}}{3}$

d) $\frac{\sqrt{5}}{3}$

e) $\frac{\sqrt{2}}{3}$

15. What is the value of $\sin\left(\frac{\pi}{2}\right) + \cos(\pi)$?

a) -1

b) 0

c) 1

d) 2

e) cannot be determined without a calculator

 © 2017 The College Board.

16. What is the value of $\sin^2(2)+\cos^2(2)$?

a) 4

b) 0

c) 1

d) $\frac{\sqrt{2}}{2}$

e) None of these

17. If $\sin(x)=\frac{1}{2}$ with $0<x<\frac{\pi}{2}$, then $\cos(2x)=$

a) $\frac{\sqrt{3}}{2}$

b) 0

c) $\frac{1}{2}$

d) 1

e) None of these

18. If $\sin(x)=\frac{\sqrt{2}}{2}$ with $0<x<\frac{\pi}{2}$, what is the value of $\tan(x)$?

a) $\sqrt{3}$

b) $\frac{1}{\sqrt{3}}$

c) 1

d) $\frac{2}{\sqrt{2}}$

e) None of these

 © 2017 The College Board.

19. The curve shown here could be a portion of the graph of $y =$

a) $\sin(x)$

b) $\cos(x)$

c) $-\sin(x)$

d) $\cos(2x)$

e) $\sin(2x)$

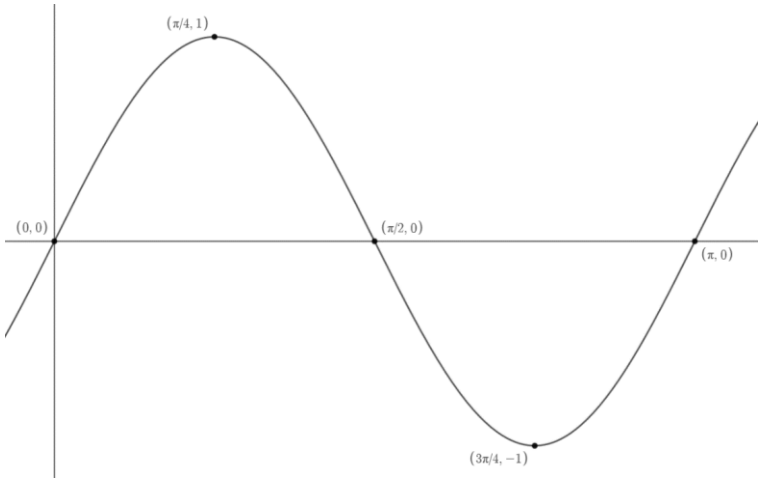

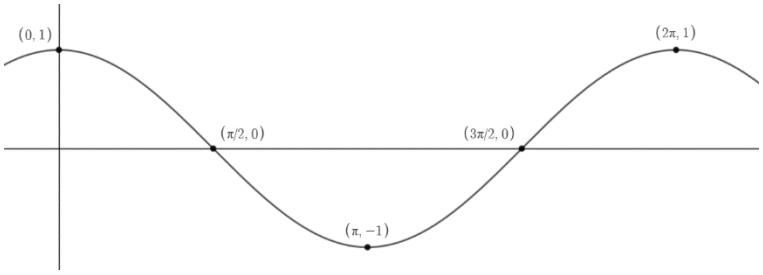

20. The curve above could be a portion of the graph of $y =$

a) $\cos x$

b) $\sin x$

c) $-\cos x$

d) $-\sin x$

e) none of these

Accuplacer Calculus Readiness Answer Key

1	2	3	4	5	6	7	8	9	10
D	A	E	C	C	E	B	E	C	D

11	12	13	14	15	16	17	18	19	20
E	A	E	D	B	C	C	C	E	A

 © 2017 The College Board.